Cambridge International AS & A Level

Cambridge International Examinations
Cambridge International Advanced Subsidiary and Advanced Level

GEOGRAPHY **9696/22**

Paper 2 Advanced Physical Options **October/November 2014**

INSERT

1 hour 30 minutes

2584476499-I

READ THESE INSTRUCTIONS FIRST

This Insert contains all the Figures and the Photograph referred to in the questions.

This document consists of **5** printed pages and **3** blank pages.

DC (SLM) 96878
© UCLES 2014

CAMBRIDGE International Examinations

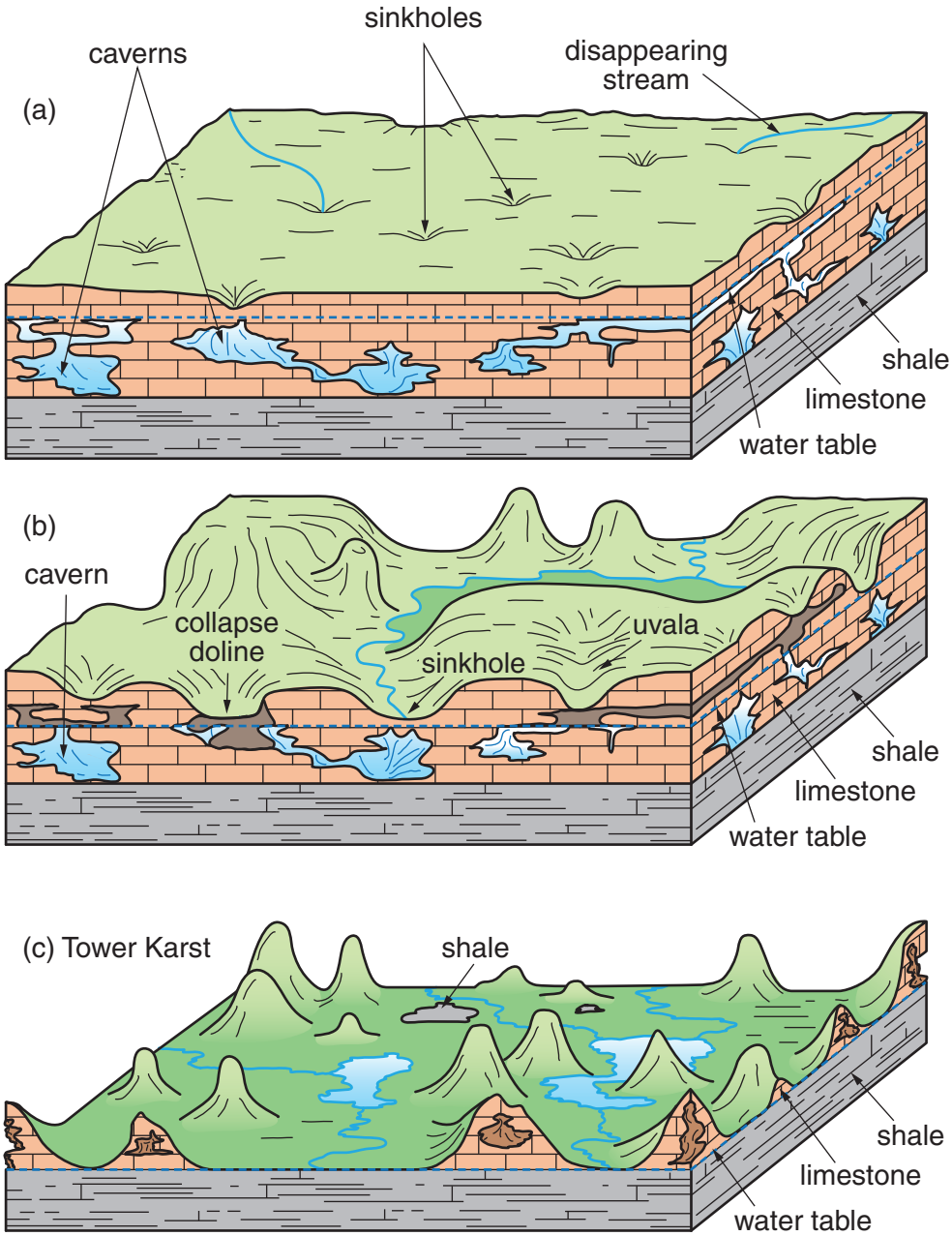

Fig. 1 for Question 2

Stages in the development of karst landforms in an area of tropical limestone

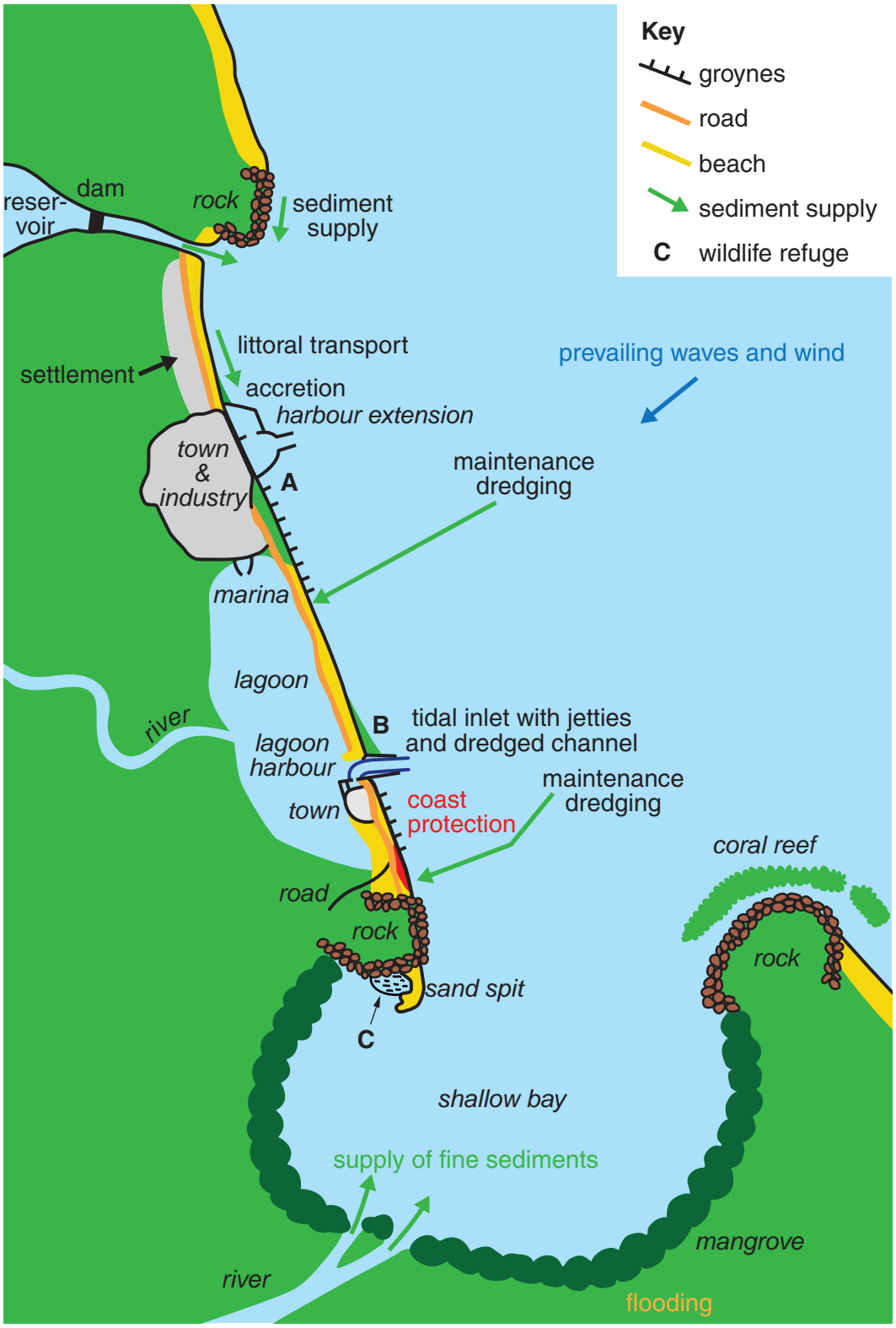

Fig. 2 for Question 4

Coastal sediment cell subject to shoreline management

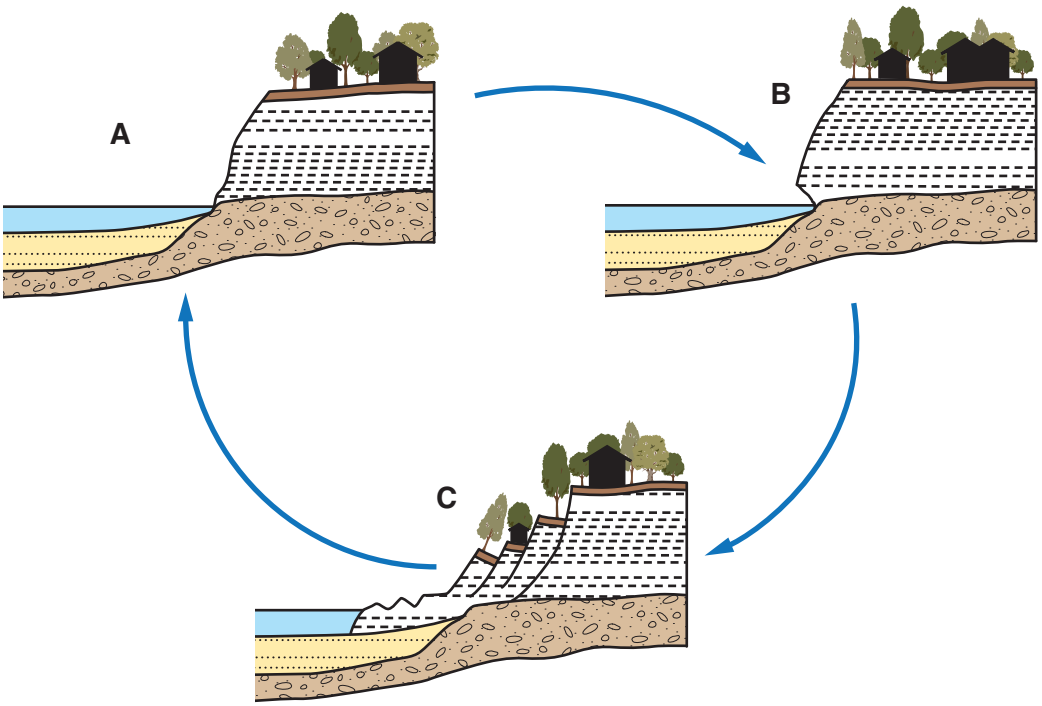

Fig. 3 for Question 5

The development of a landslide on a cliff or river bluff

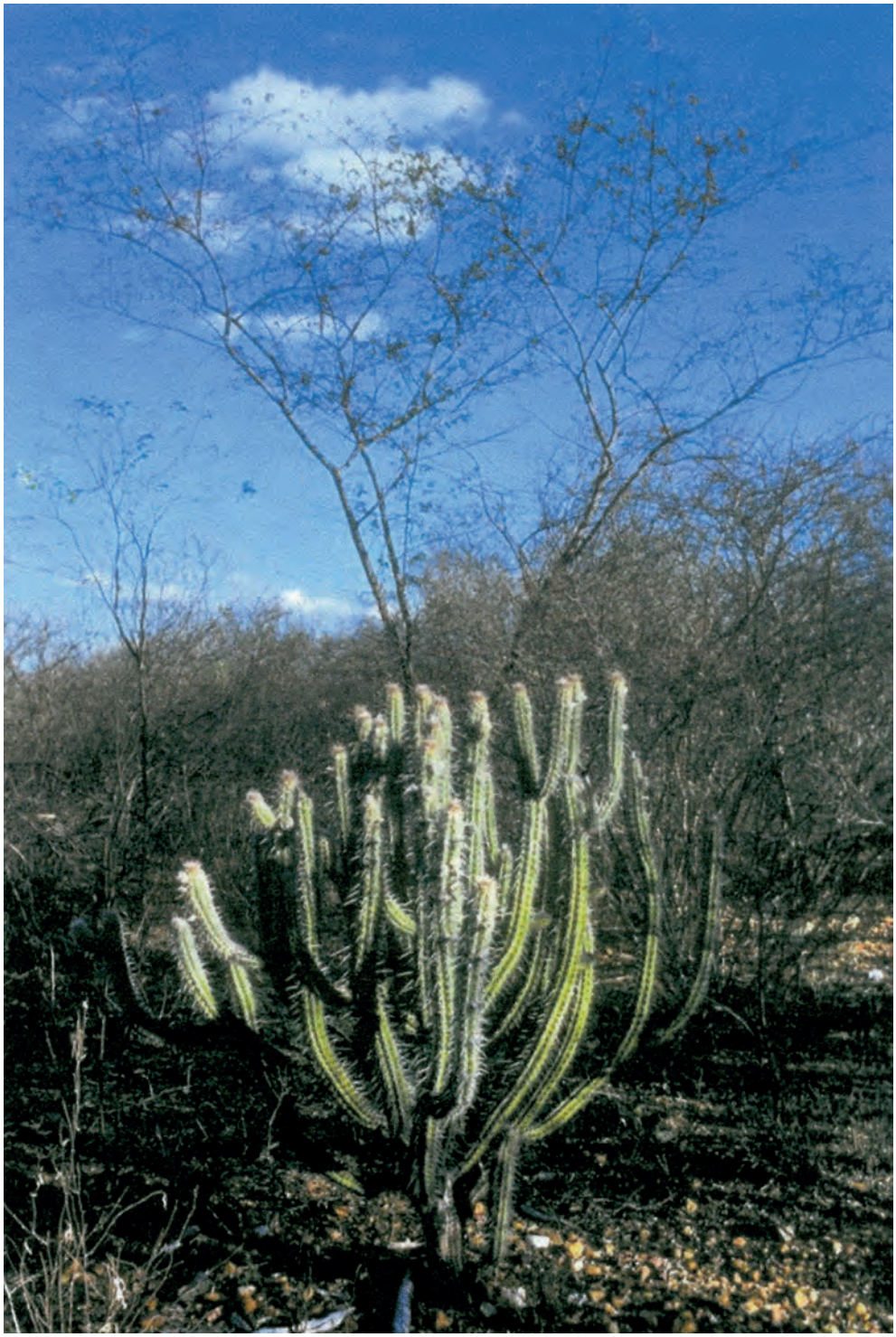

Photograph A for Question 7

Vegetation in an area of a hot and dry climate

© UCLES 2014

BLANK PAGE

© UCLES 2014

BLANK PAGE

© UCLES 2014

BLANK PAGE

Copyright Acknowledgements:

Question 2 Fig. 1	© http://go.owu.edu/~jbkrygie/krygier_html/geog_111/geog_111_lo/geog_111_takehome.html
Question 4 Fig. 2	© http://www.townplanning.sabah.gov.my/iczm/Reports/Shoreline%20Management/mst21.jpg
Question 5 Fig. 3	Adapted from: © http://www.maine.gov/dacf/mgs/hazards/landslides/facts/landslide.htm
Question 7 Photograph A	© Jacques Jangoux 2007.

Permission to reproduce items where third-party owned material protected by copyright is included has been sought and cleared where possible. Every reasonable effort has been made by the publisher (UCLES) to trace copyright holders, but if any items requiring clearance have unwittingly been included, the publisher will be pleased to make amends at the earliest possible opportunity.

Cambridge International Examinations is part of the Cambridge Assessment Group. Cambridge Assessment is the brand name of University of Cambridge Local Examinations Syndicate (UCLES), which is itself a department of the University of Cambridge.

© UCLES 2014